Telling the Time in Five-Minute Intervals

I can tell and write the time in 5-minute intervals.

1)

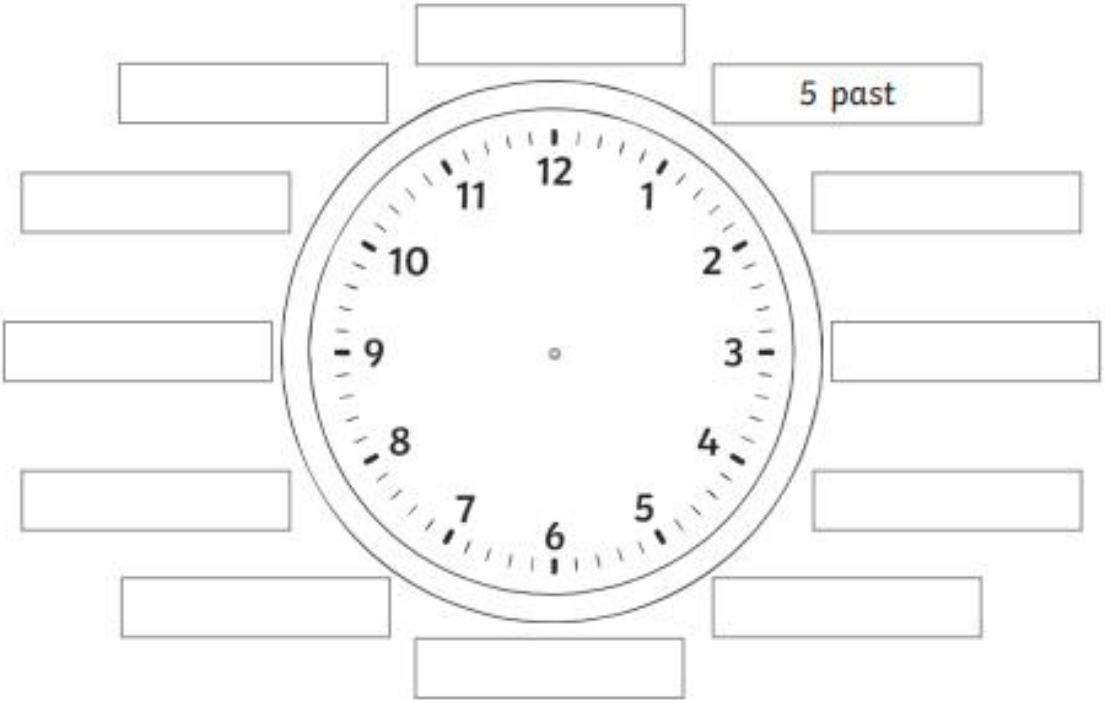

Label the outside of this clock to help you to tell the time in 5-minute intervals. The first one has been done for you.

2) Write the time shown underneath each clock.

a)

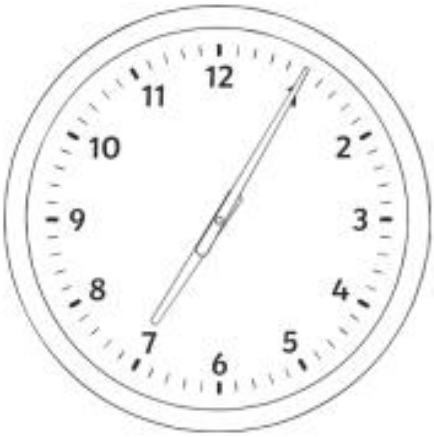

b)

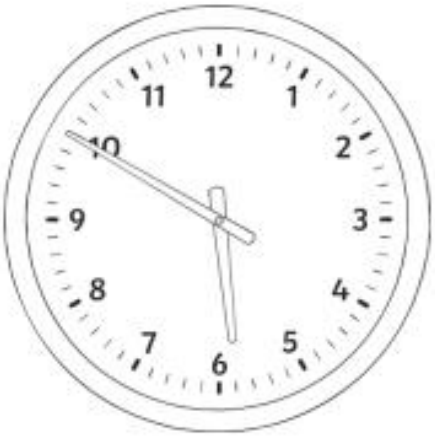

c)

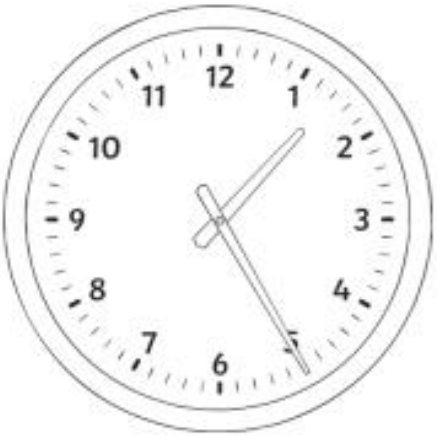

d)

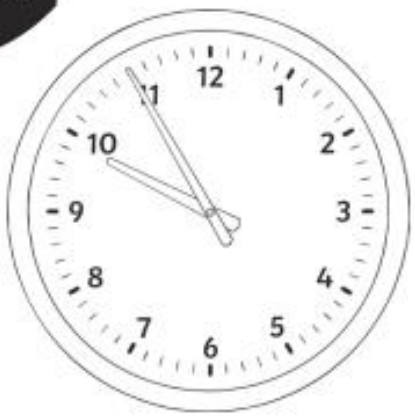

e)

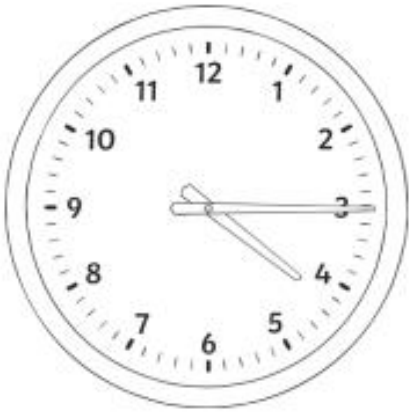

f)

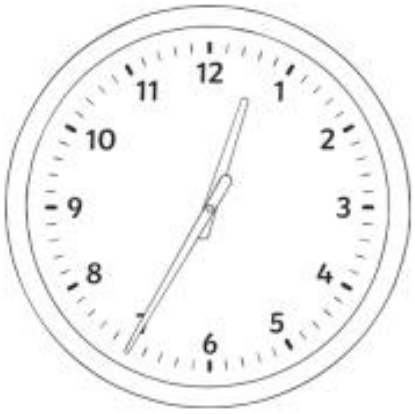

g)

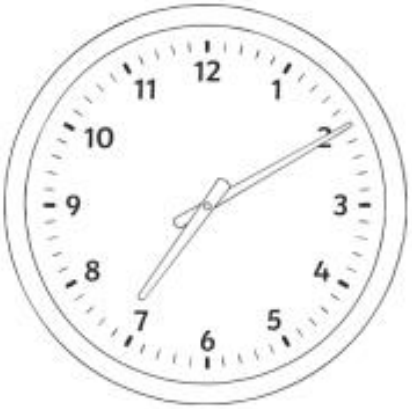

h)

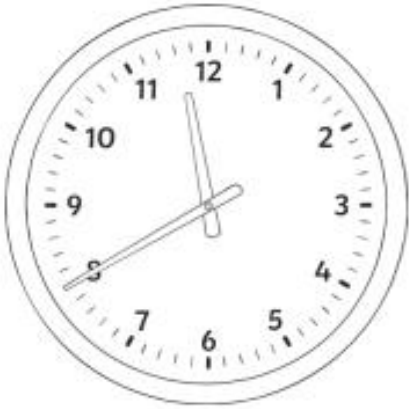

3) Draw hands on each clock to show the time.

a)

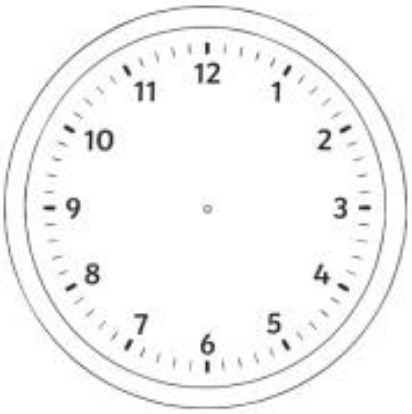

5 past 3

b)

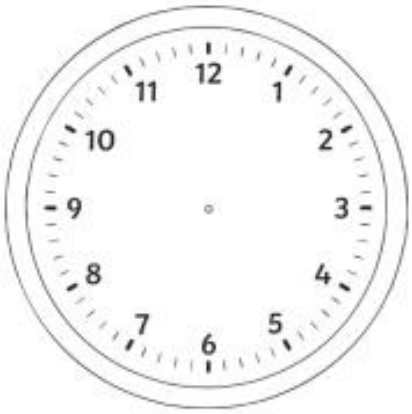

quarter to 6

c)

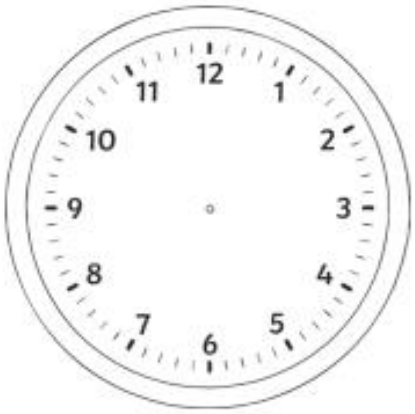

25 to 5