My World and Me

Today we will be...

Creating a map with a key.

There are lots of different ways to record where a place is and what it looks like. How would you record London?

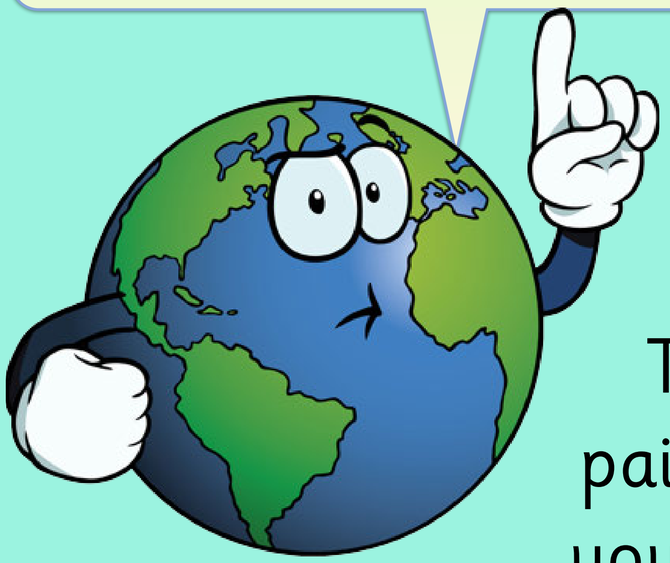

Think, pair, share your ideas.

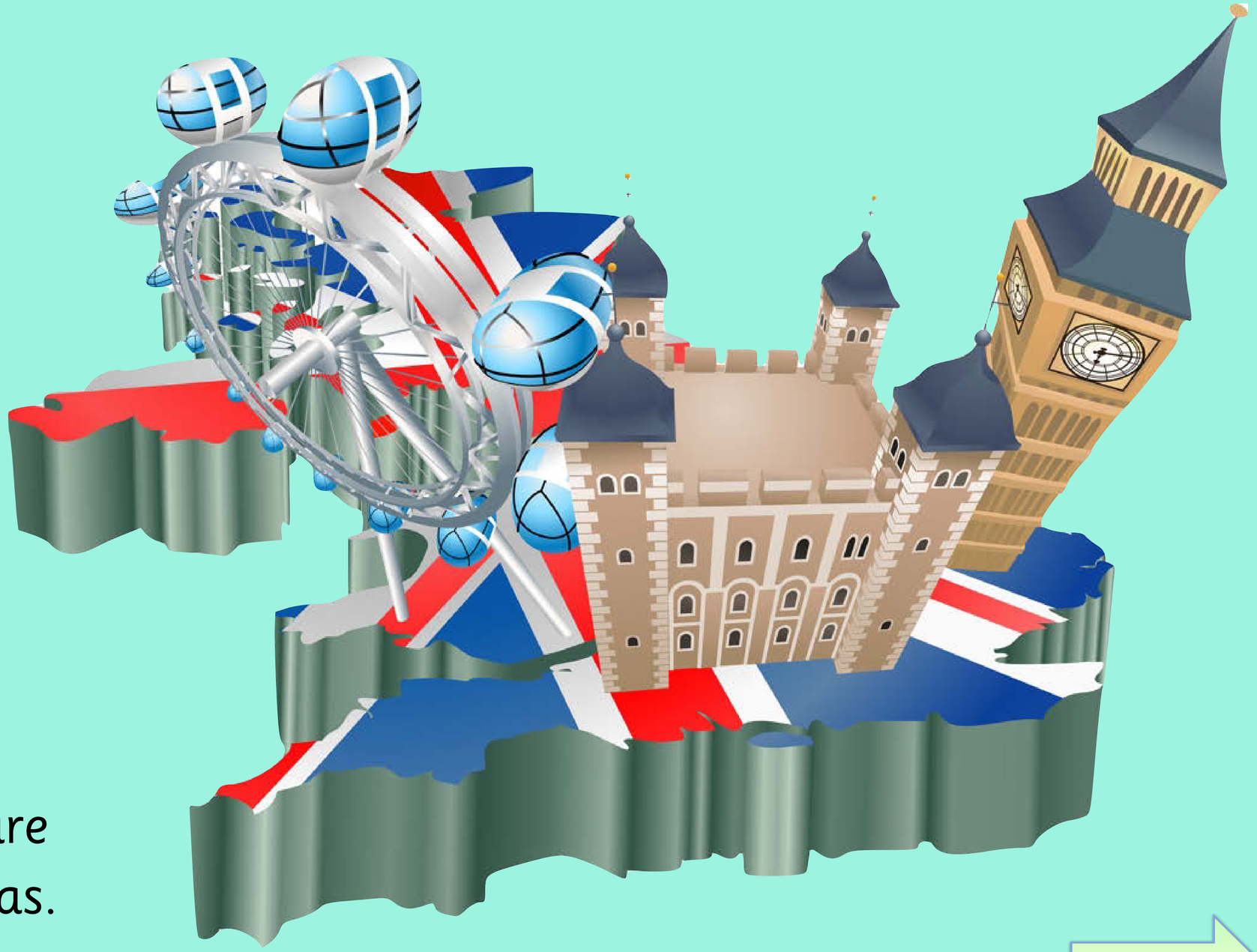

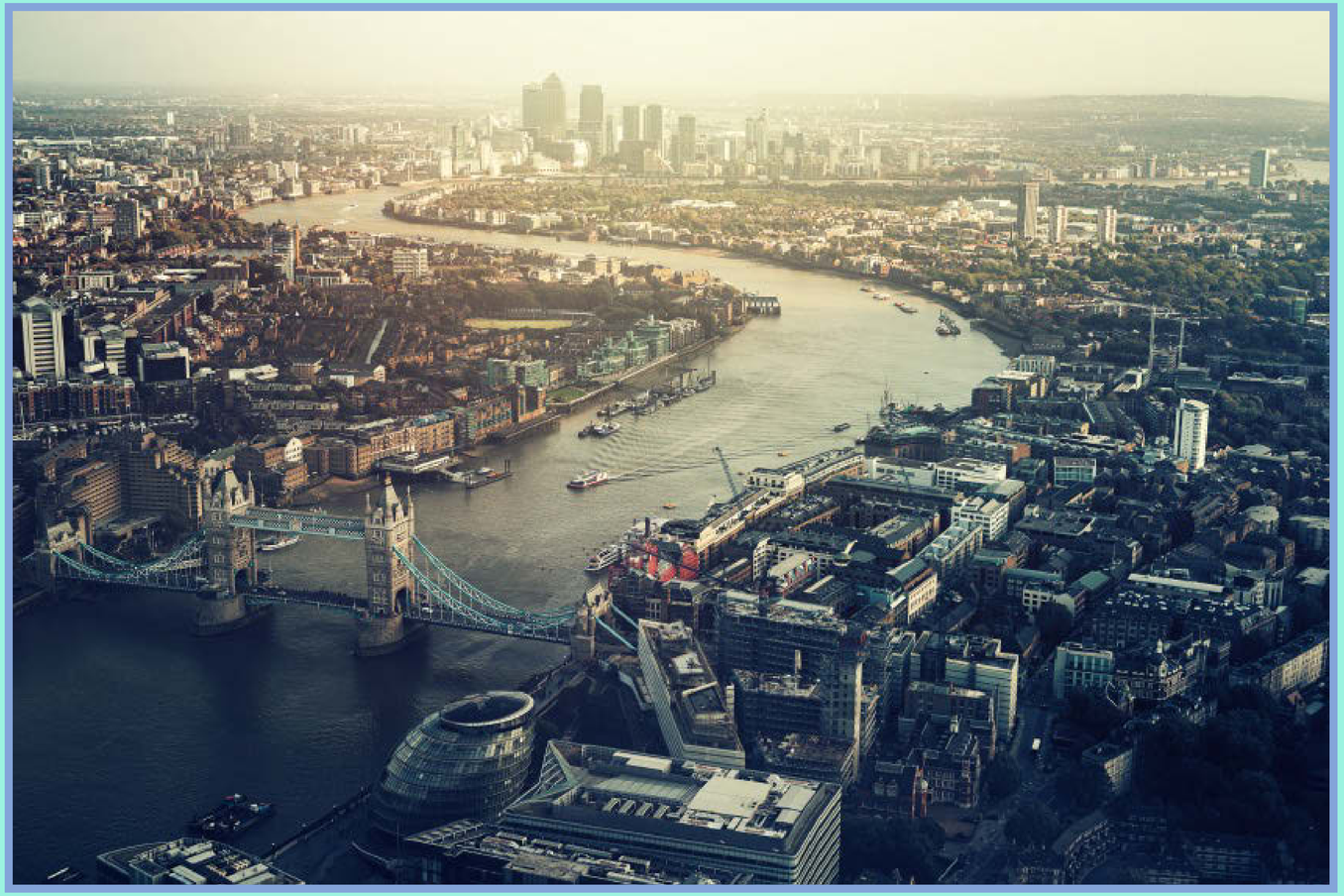

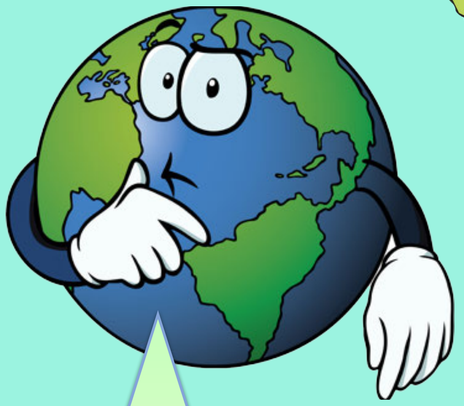

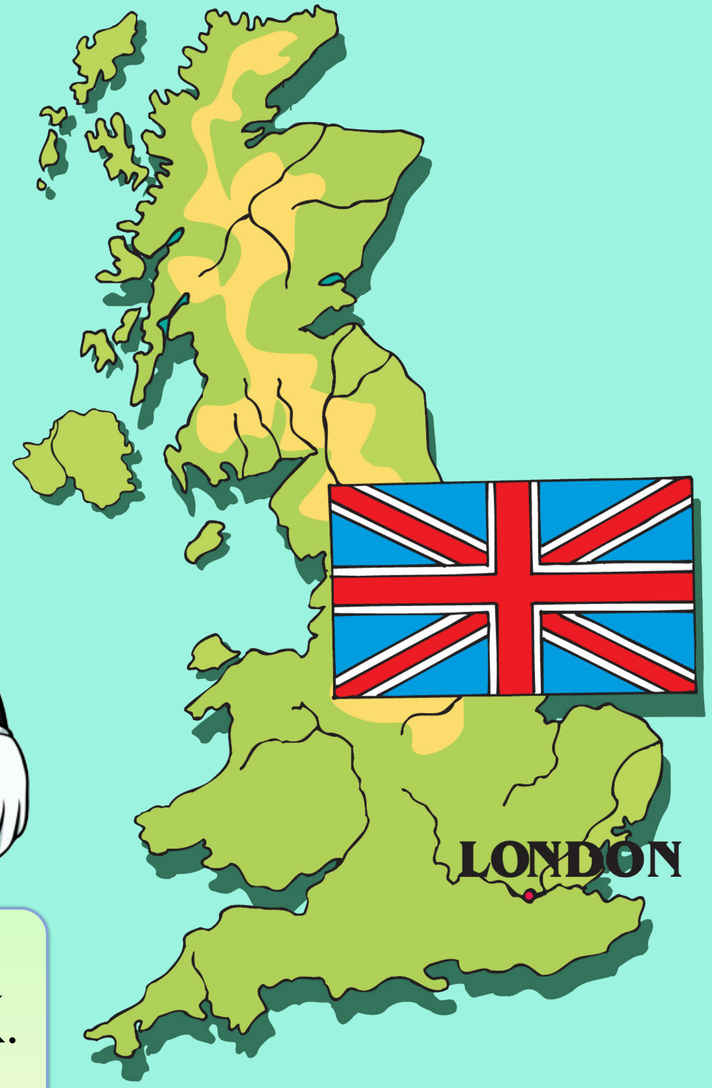

The photograph shows what some of London looks like from above and the map on the right shows where London is in the UK. Do you think you would be able to find your way around London using this photo or this map?

Think, pair, share your ideas.

I think I would find it easier to find my way around London using a street map than a photograph!

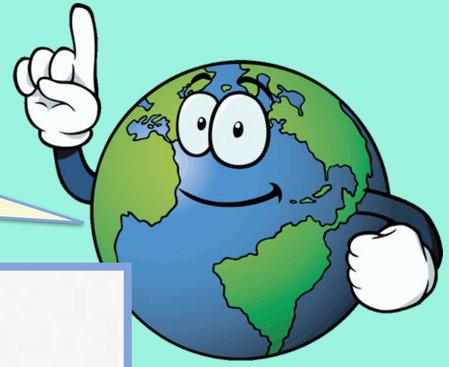

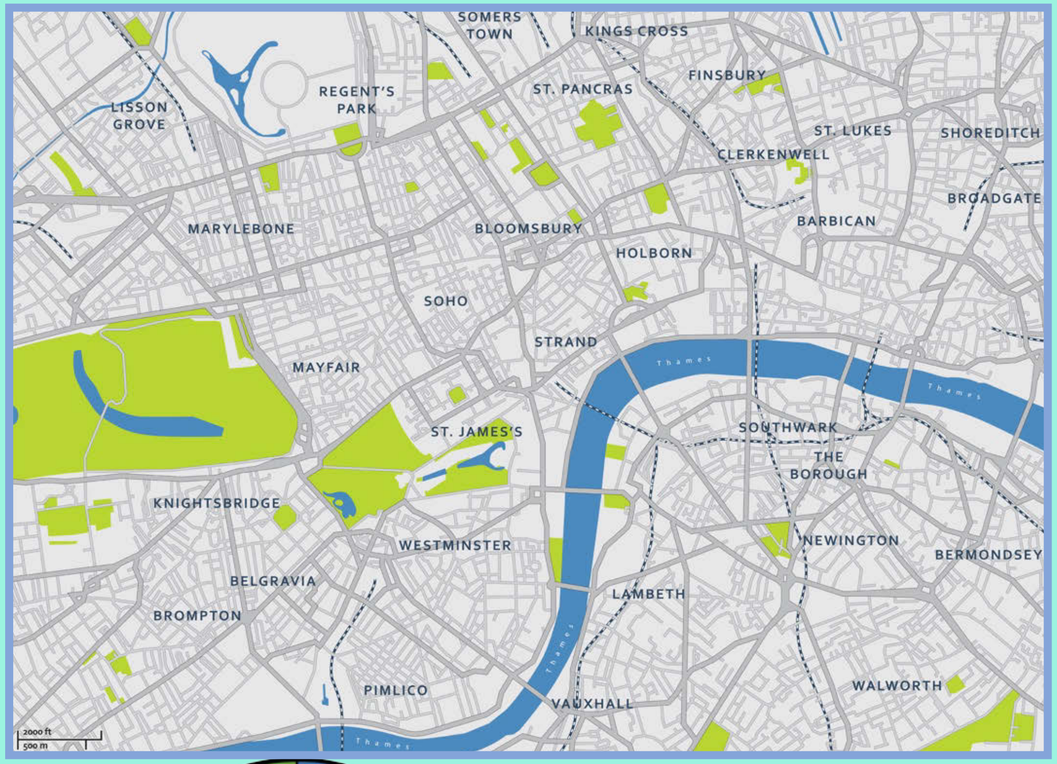

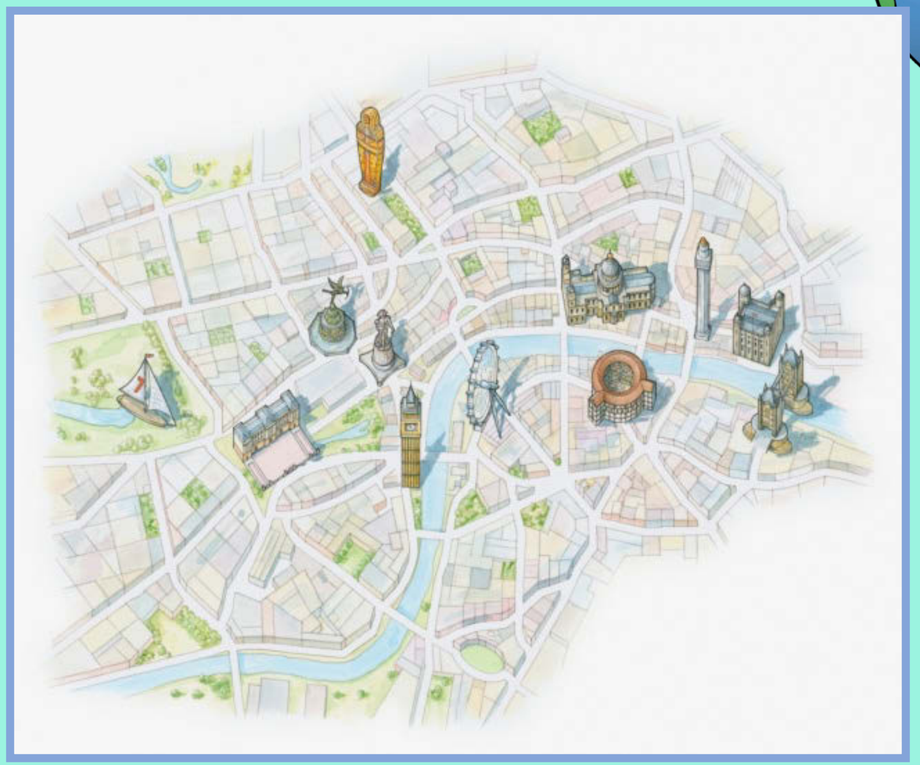

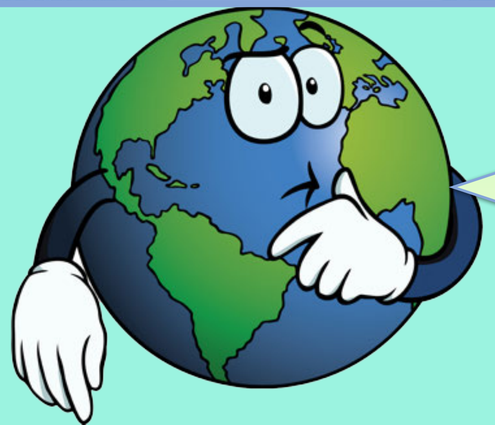

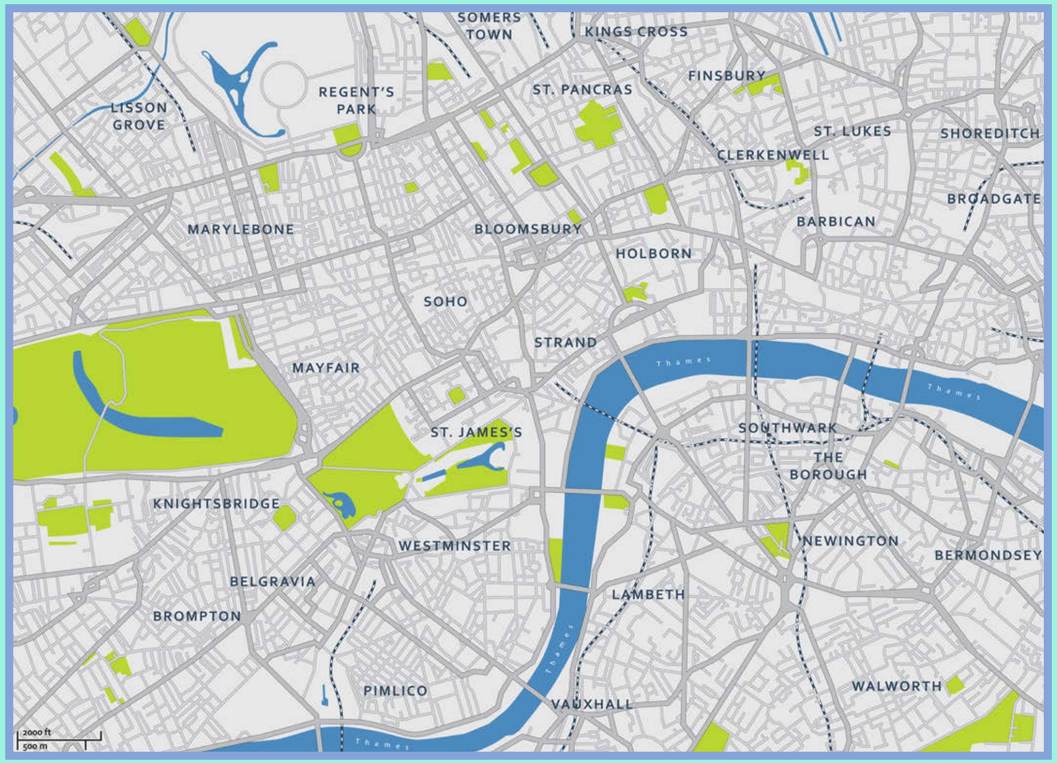

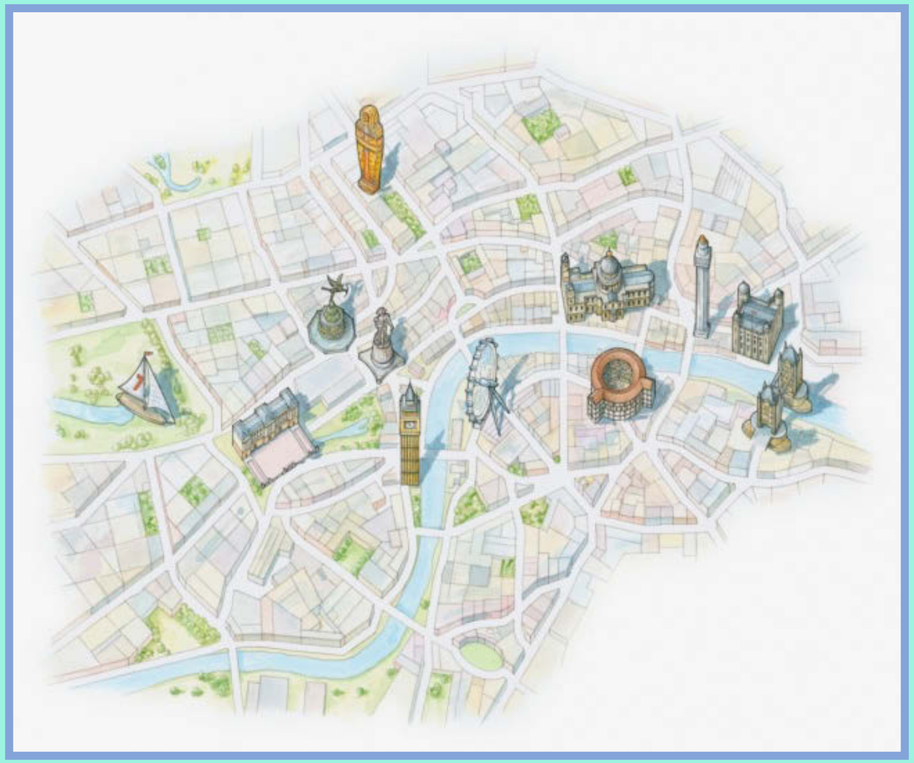

How are these maps different?
How are they similar?
Which do you think would be easiest to use?

Think, pair, share your ideas.

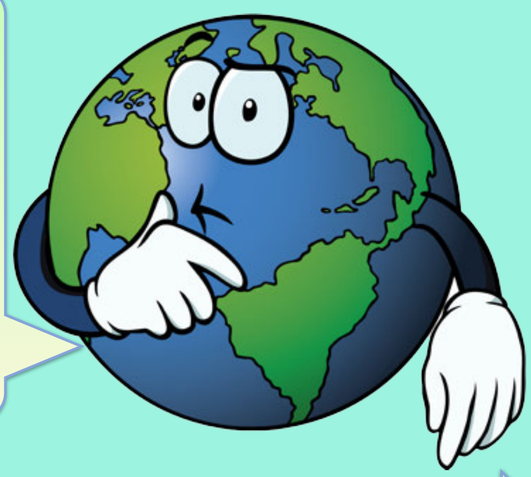

These two maps are of the same area in London. The map on the left shows where the river, the roads, the parks and the train tracks are. The map on the right also has landmarks on it. Do all maps look the same?

Think, pair, share your ideas.

How a map looks depends on who made it and its purpose!

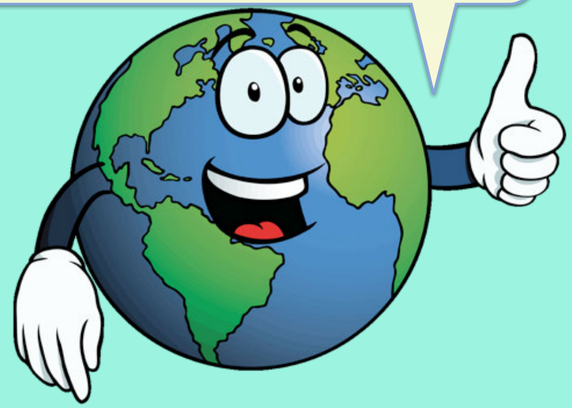

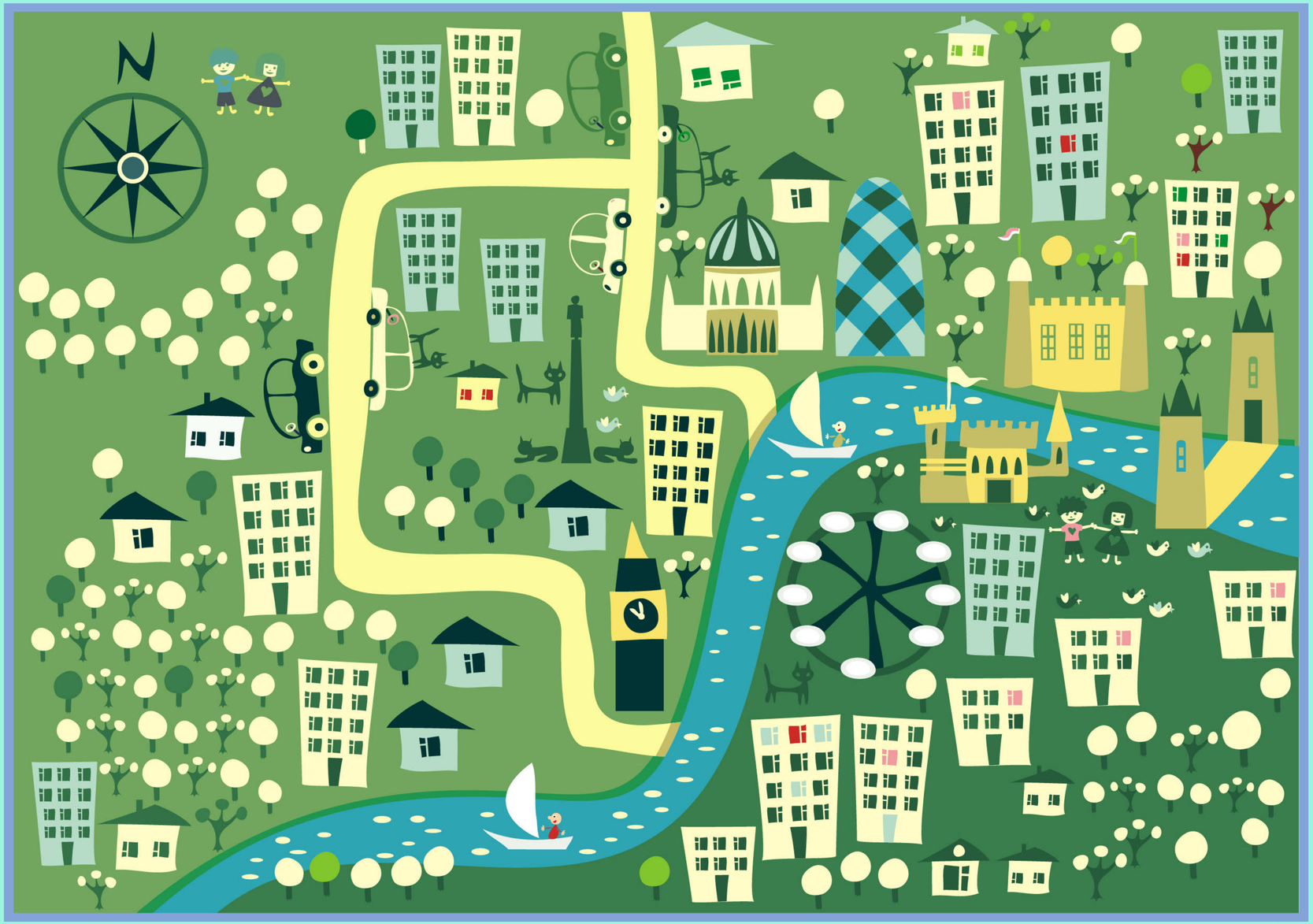

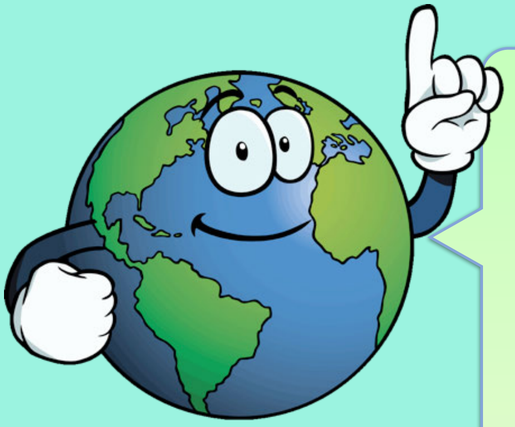

I made this map of London. I included my favourite things and I only drew the roads I normally travel on. It might not be a very detailed map but it reminds me of the places in London that are important to me.

This map shows Jan's house and her school. Can you explain the route she travels to school?

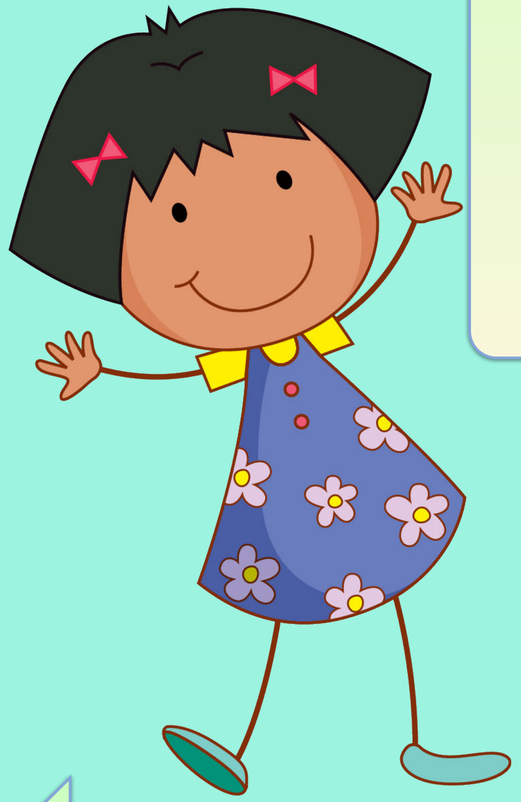

Think, pair, share your ideas.

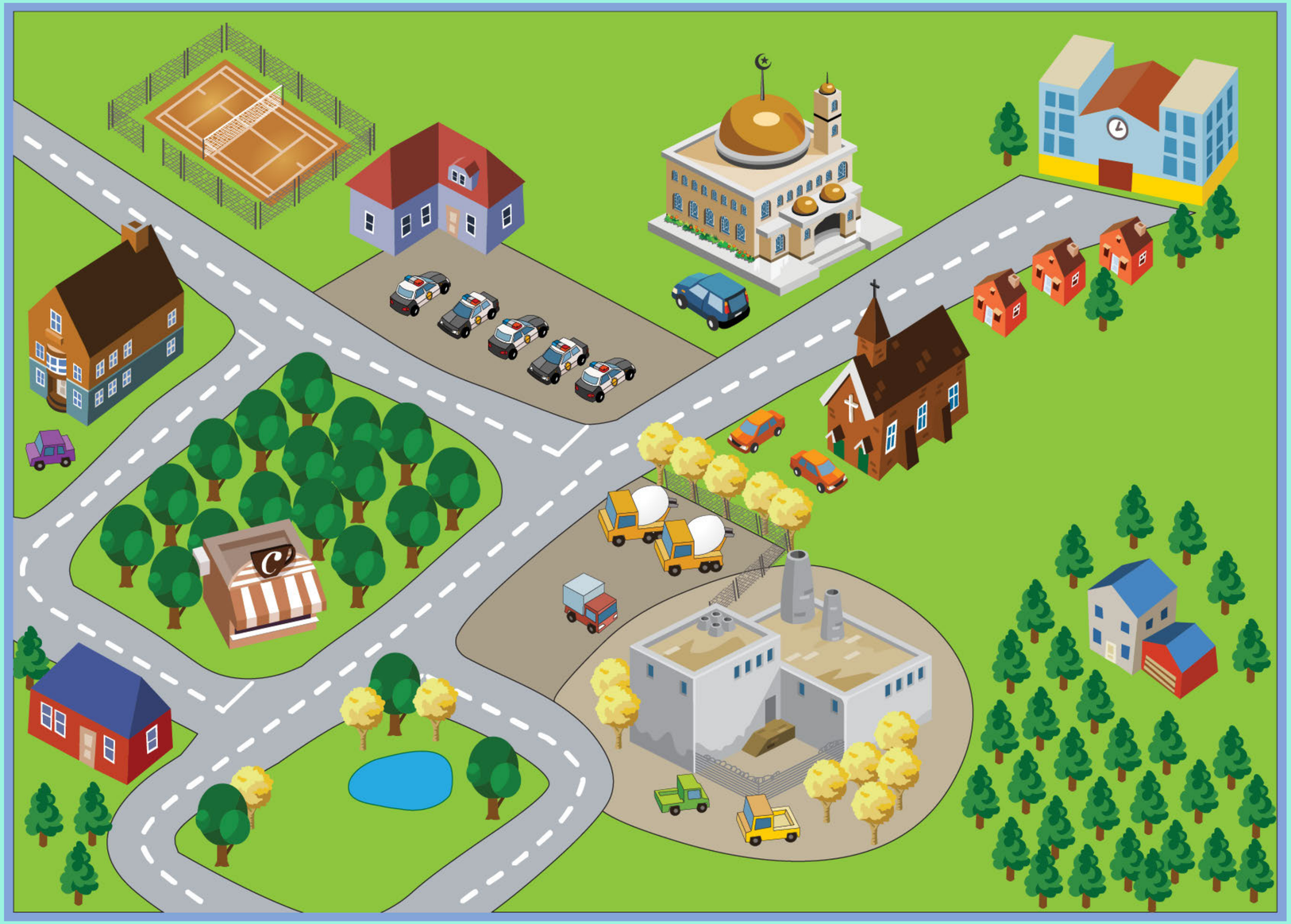

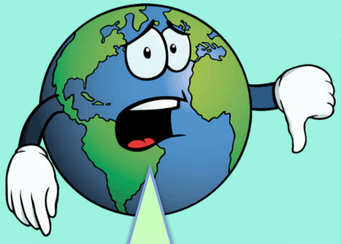

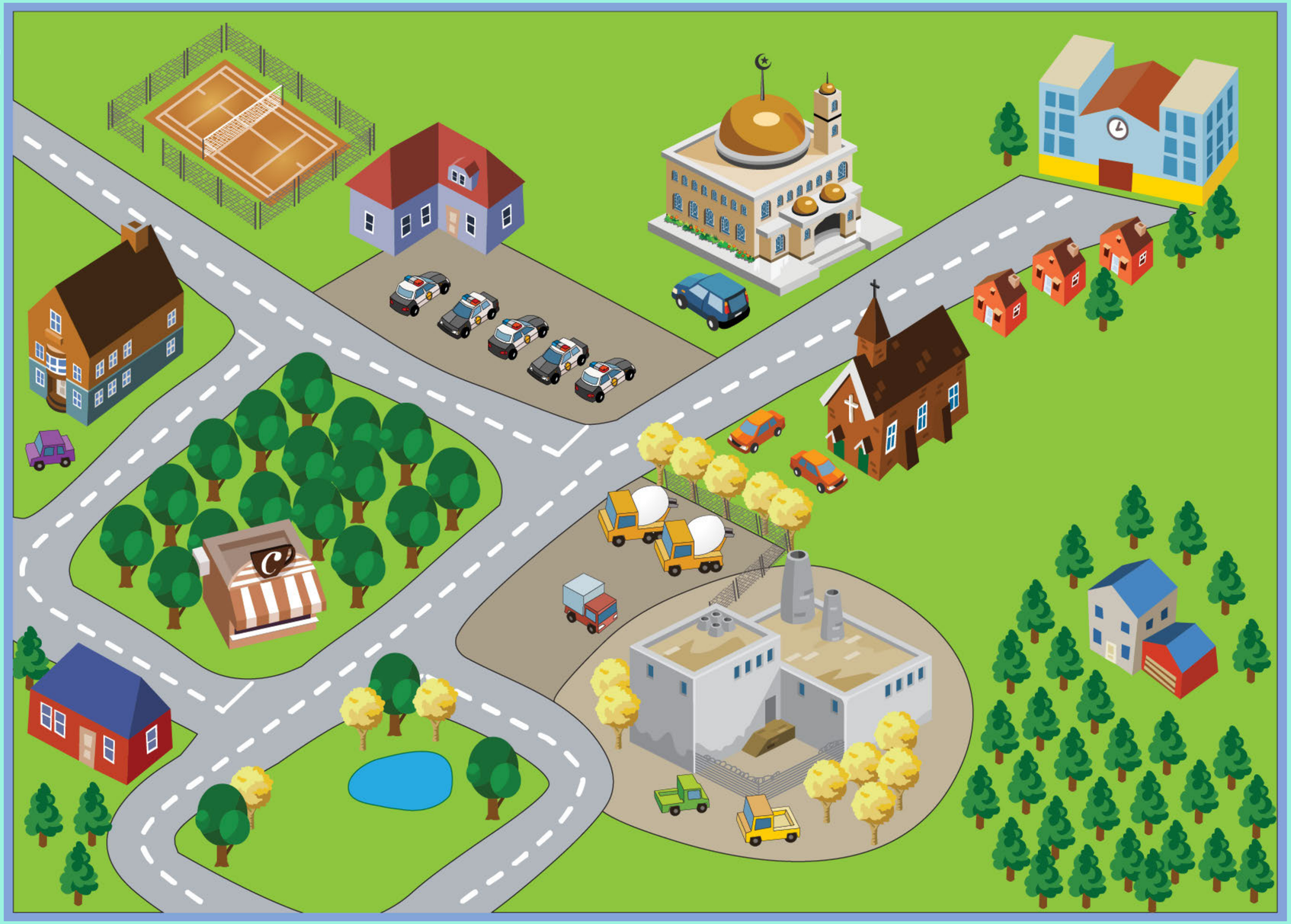

Oh dear, I forgot to show you the key for the map! Before you can work out how Jan gets to school you need to find her house and the school on the map.

- Jess' house
- School
- Joseph's house
- Church
- Café
- Mosque
- Farm
- Police station
- Tennis courts
- Factory

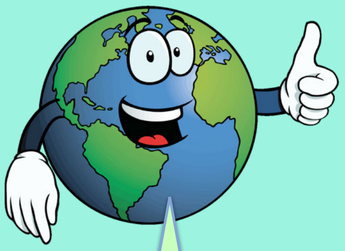

How do you think she will get to school? Is there only one route she can go?

Think, pair, share your ideas.

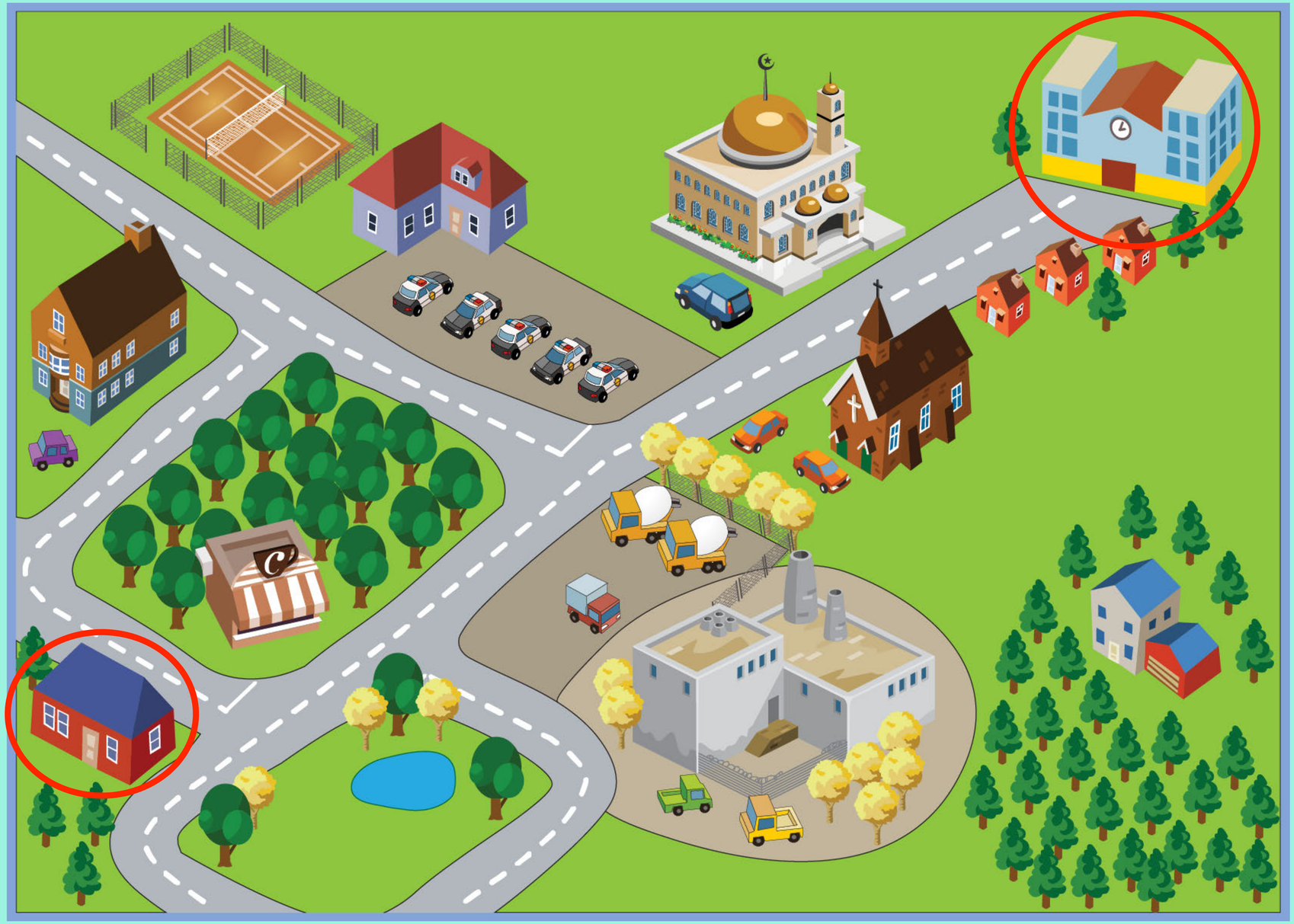

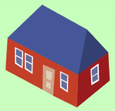
Jess' house

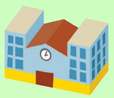
School

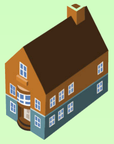
Joseph's house

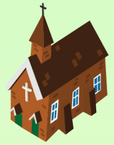
Church

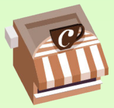
Café

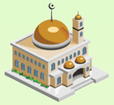
Mosque

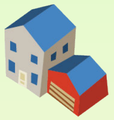
Farm

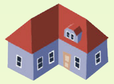
Police station

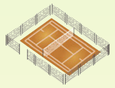
Tennis courts

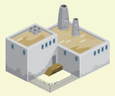
Factory

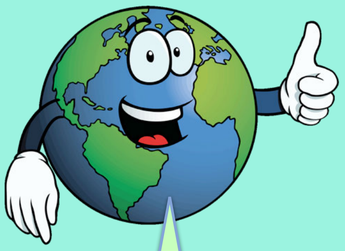

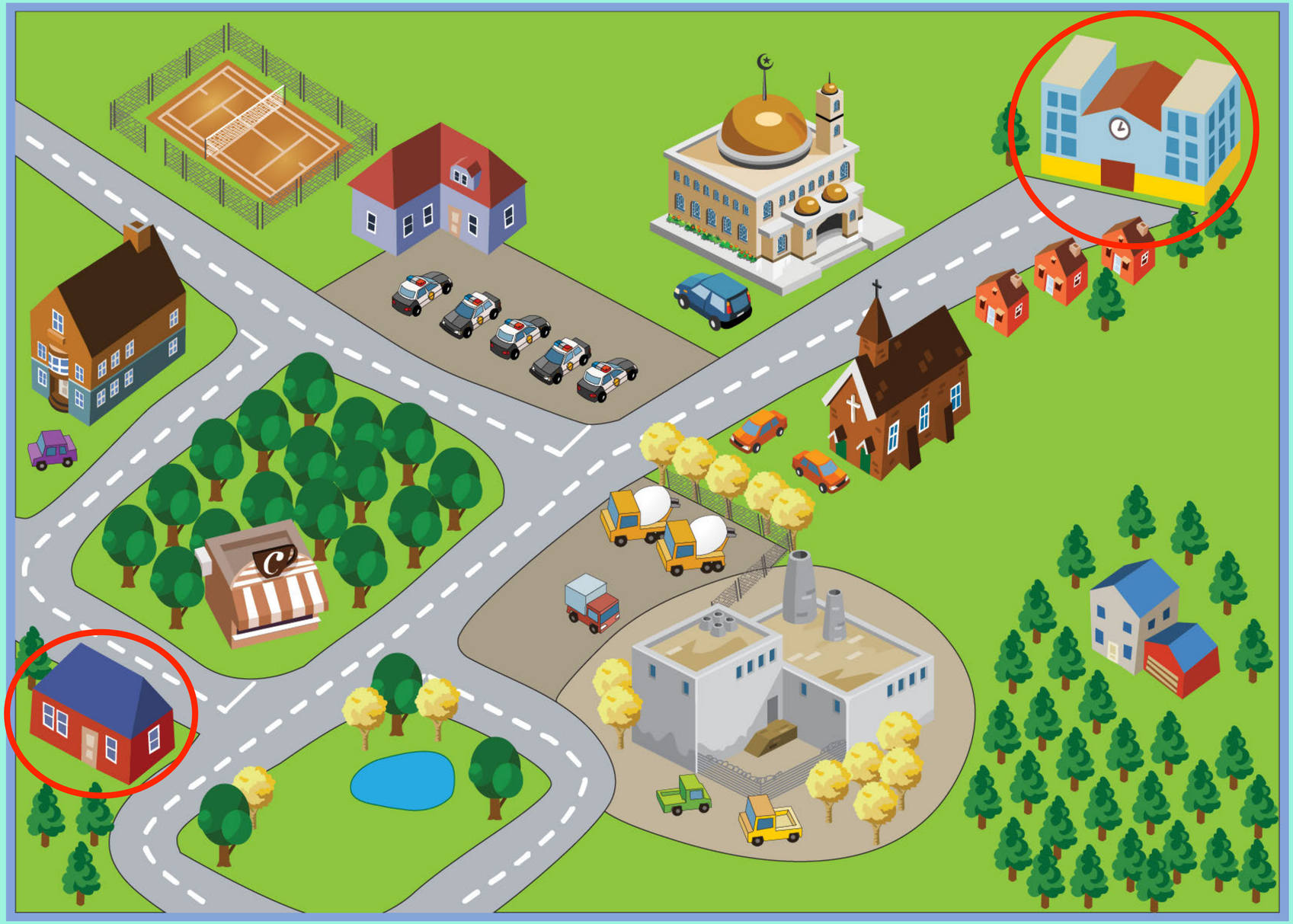

There are a few different routes Jan could travel to school. Can you follow this route on the map?

Jan leaves her house and walks straight between the two parks, past the pond on her right and the café on her left. Next she walks past the factory car park and the police car park. She walks straight up the road, past the church and the mosque and into school.

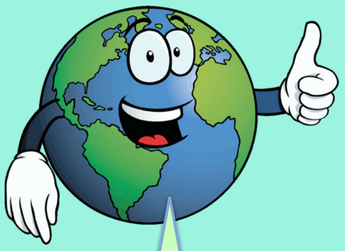

She took this route!

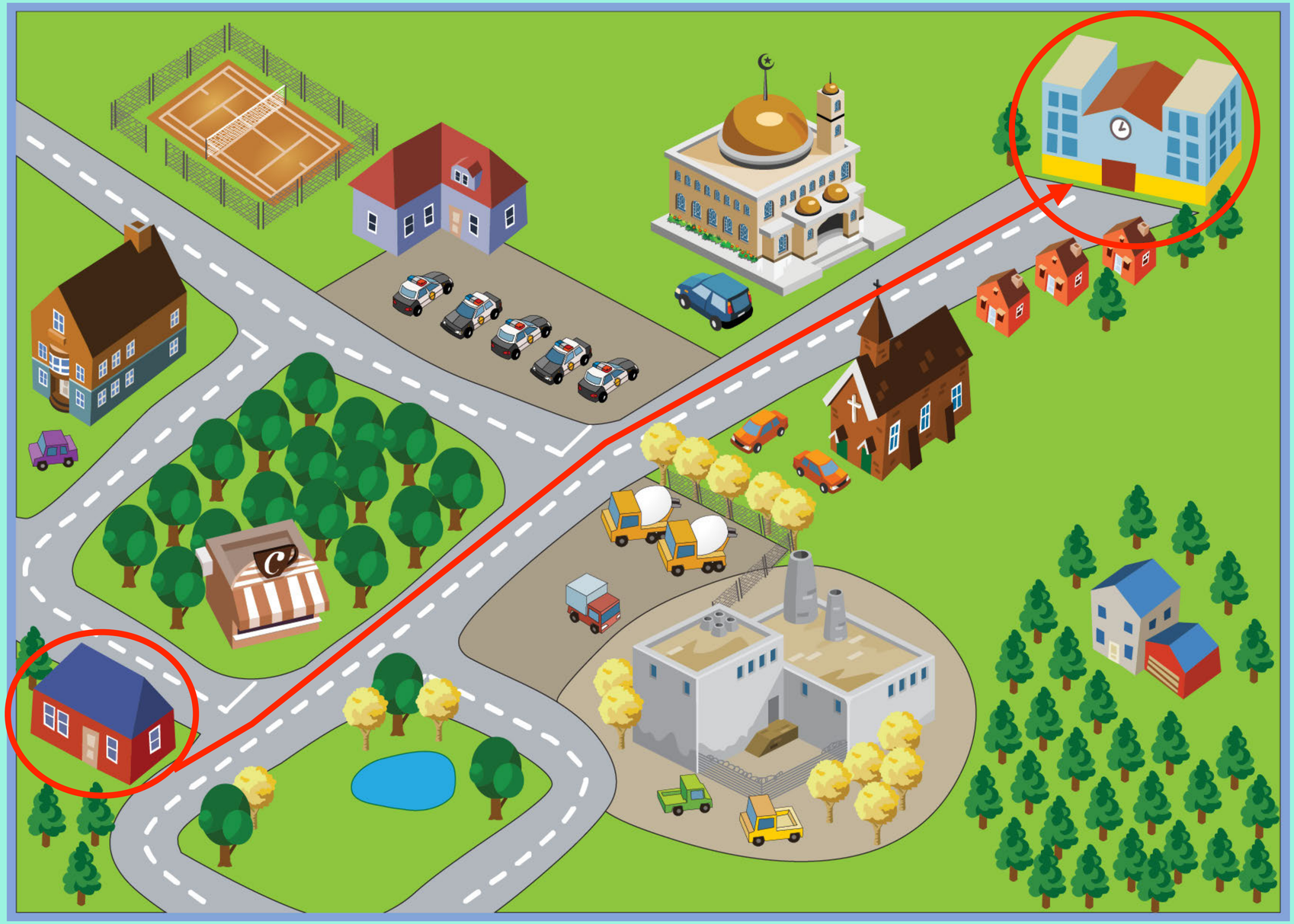

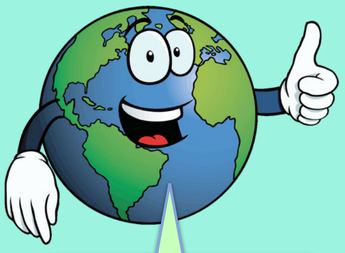

Jan leaves her house and walks straight between the two parks, past the pond on her right and the café on her left. Next she walks past the factory car park and the police car park. She walks straight up the road, past the church and the mosque and into school.

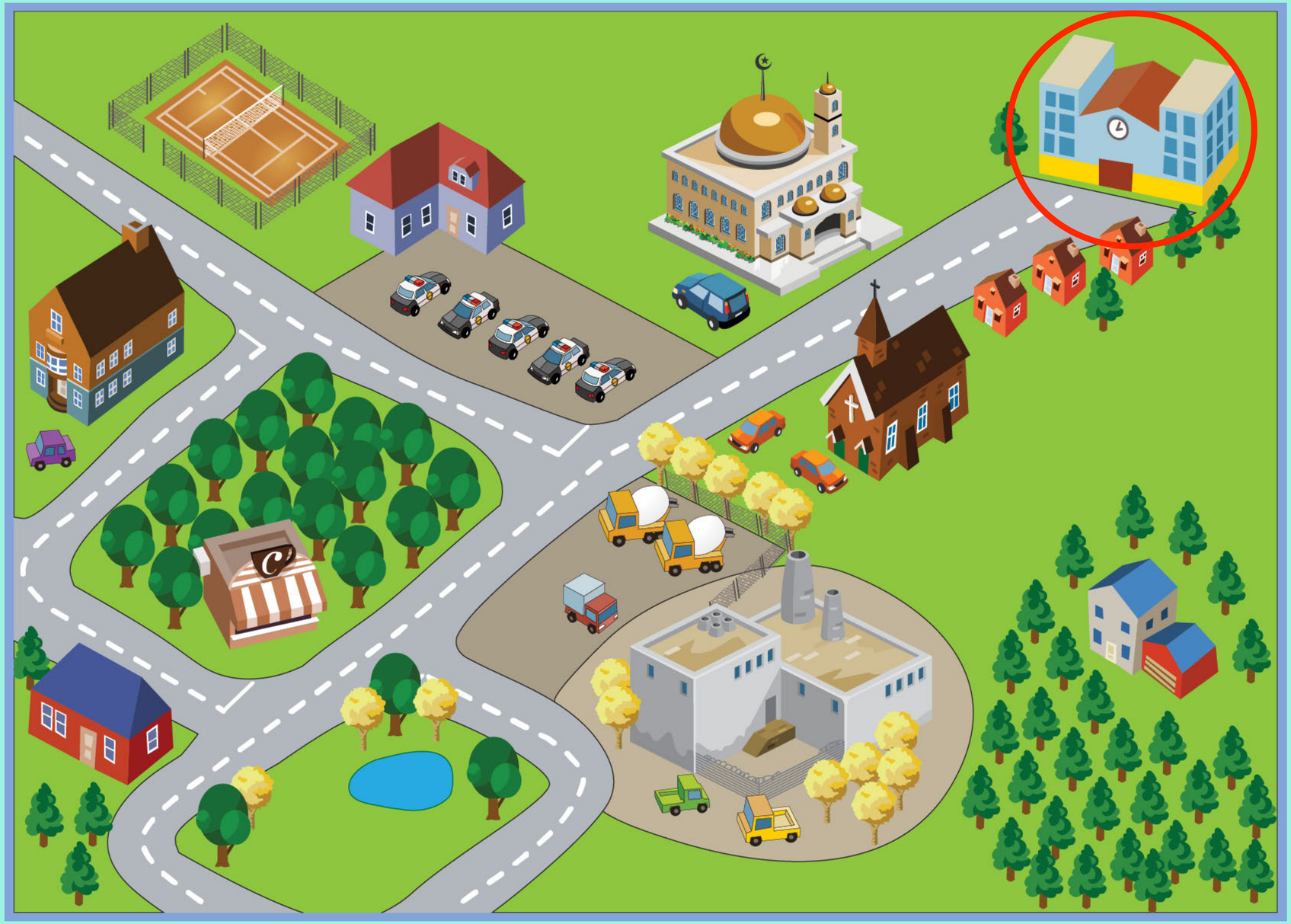

When Jan finishes school she likes to walk with her friend Joseph to the tennis courts. When they have played a game they walk home. Can you plan their route?

- Jess' house
- School
- Joseph's house
- Church
- Café
- Mosque
- Farm
- Police station
- Tennis courts
- Factory

Plenary

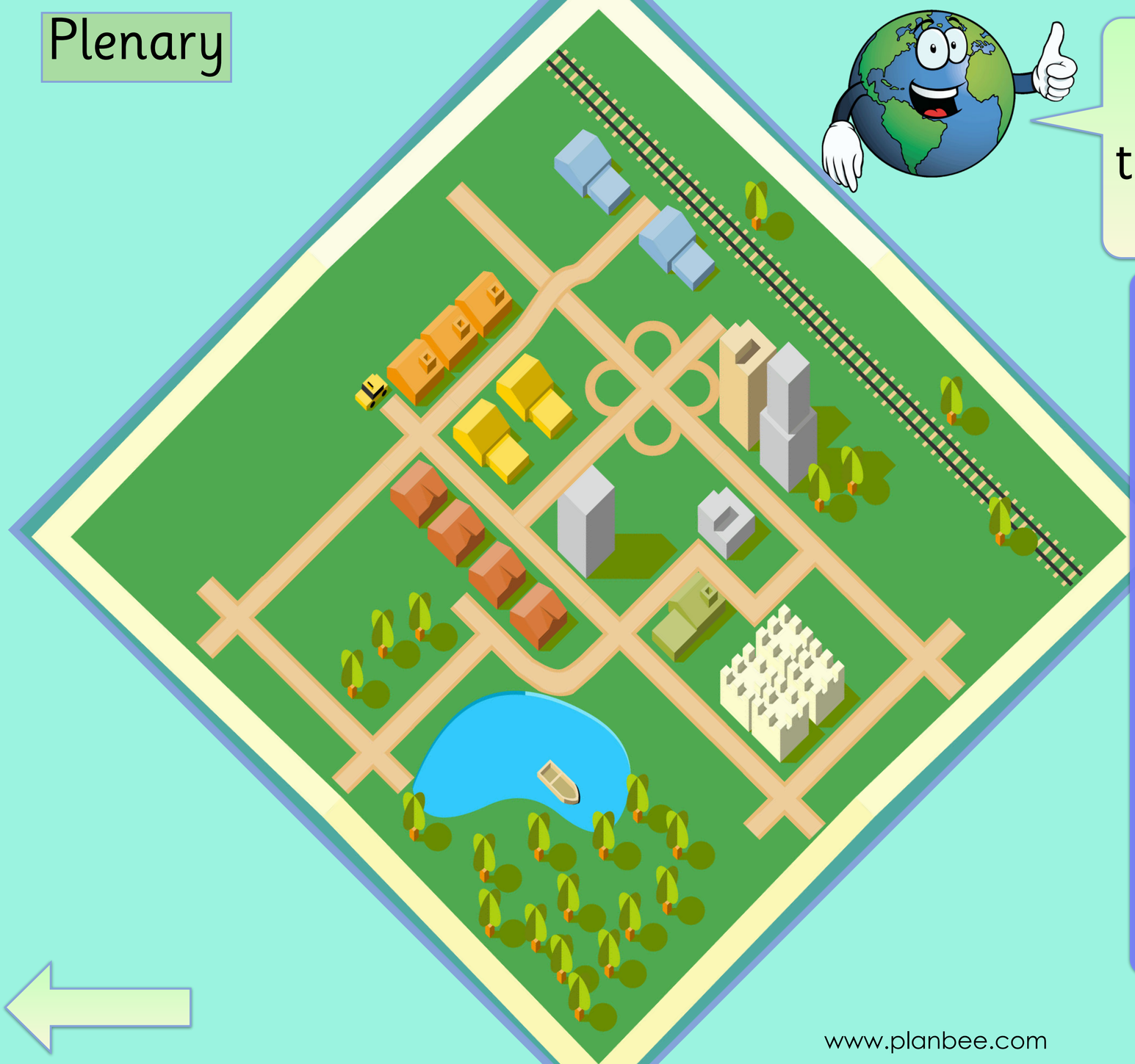

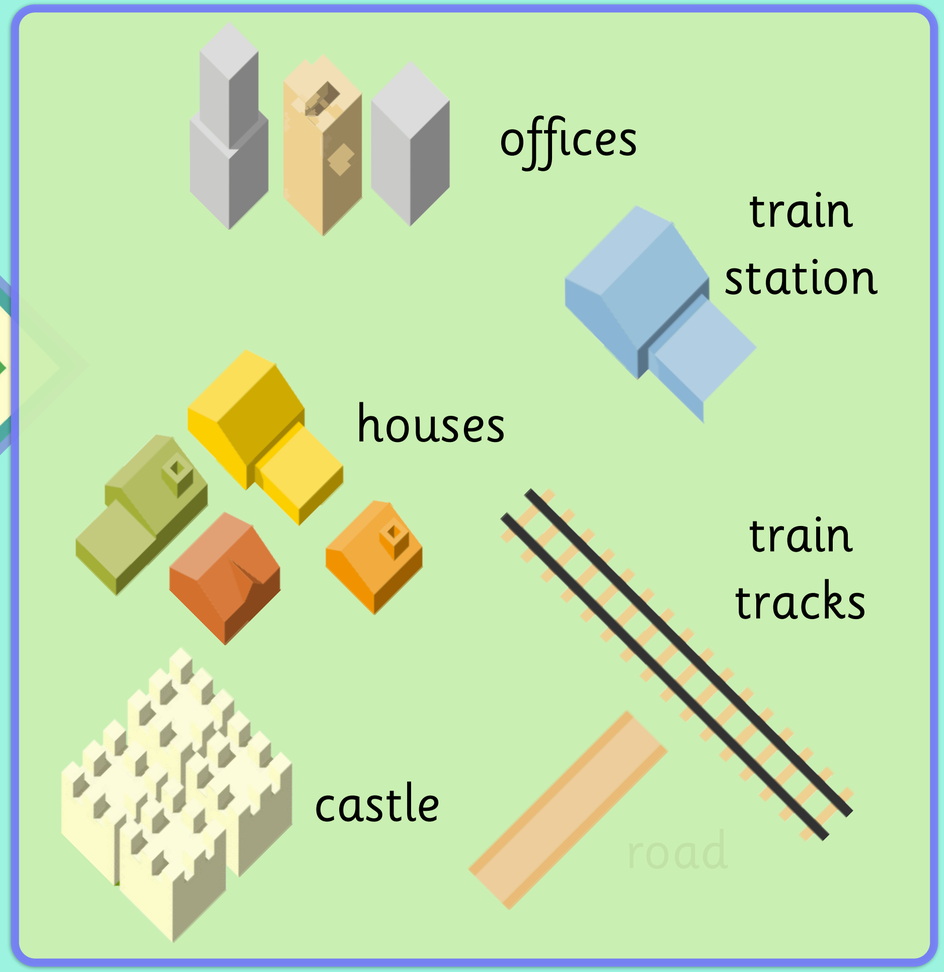

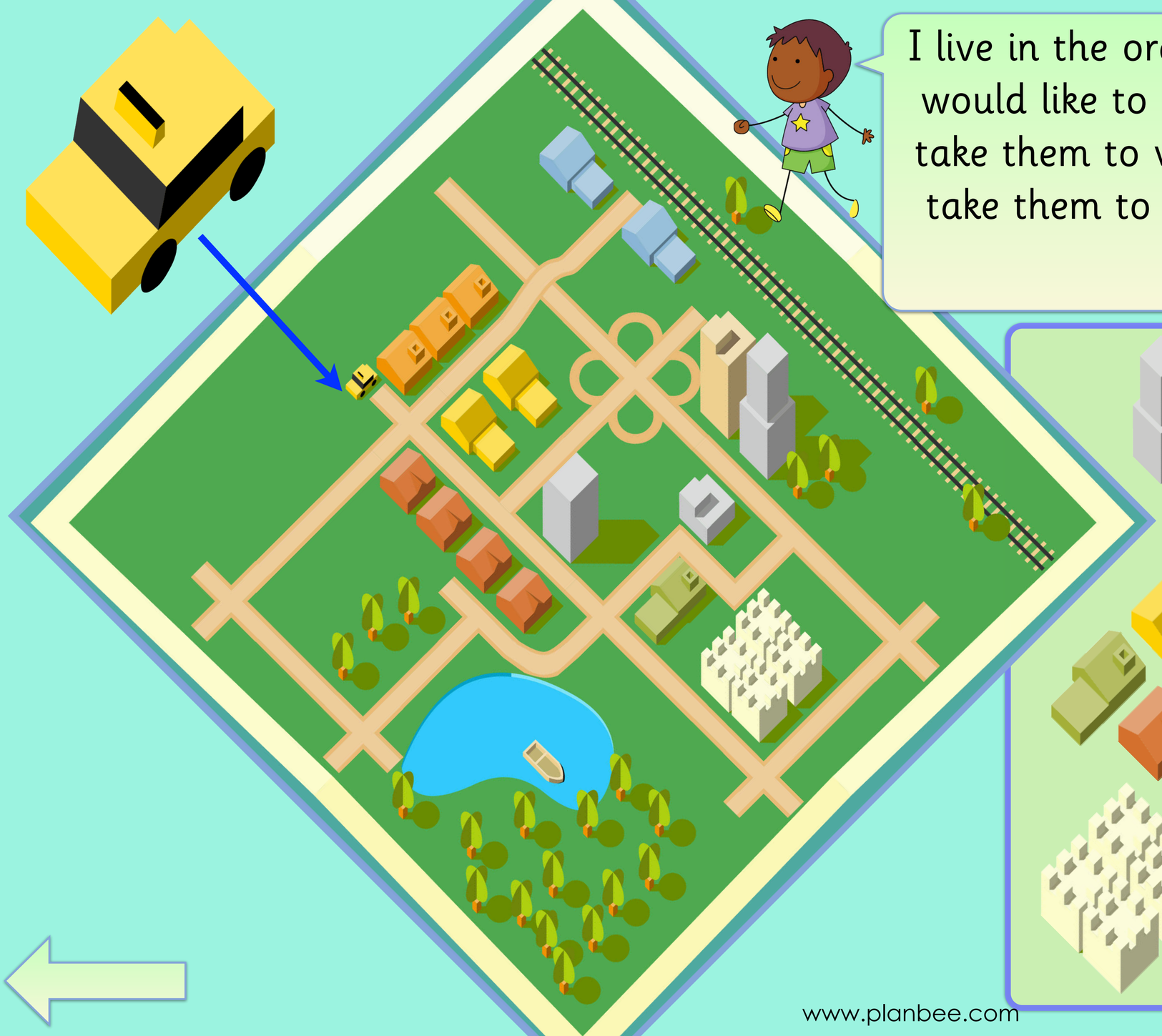

Can you see where each of these features are on the map?

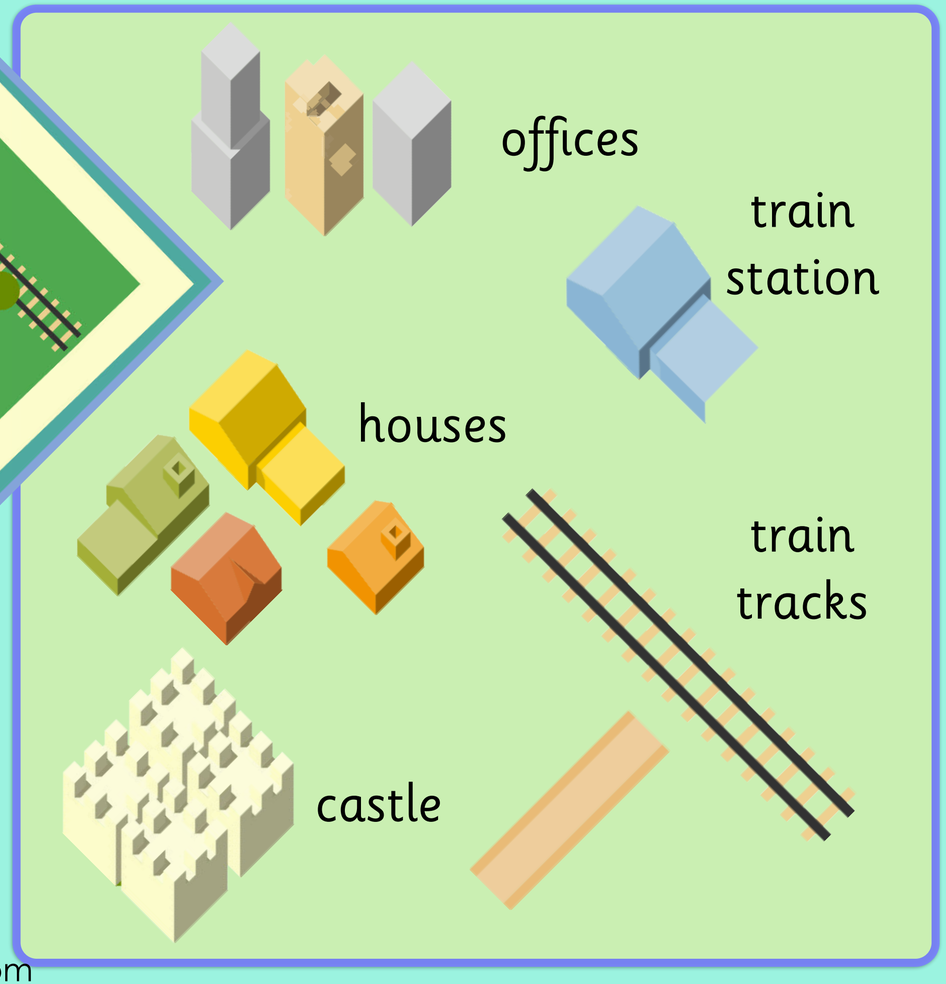

I live in the orange house next to the yellow car. I would like to pick my friend up from the station, take them to visit something interesting and then take them to my house. Please can you help me plan a route?